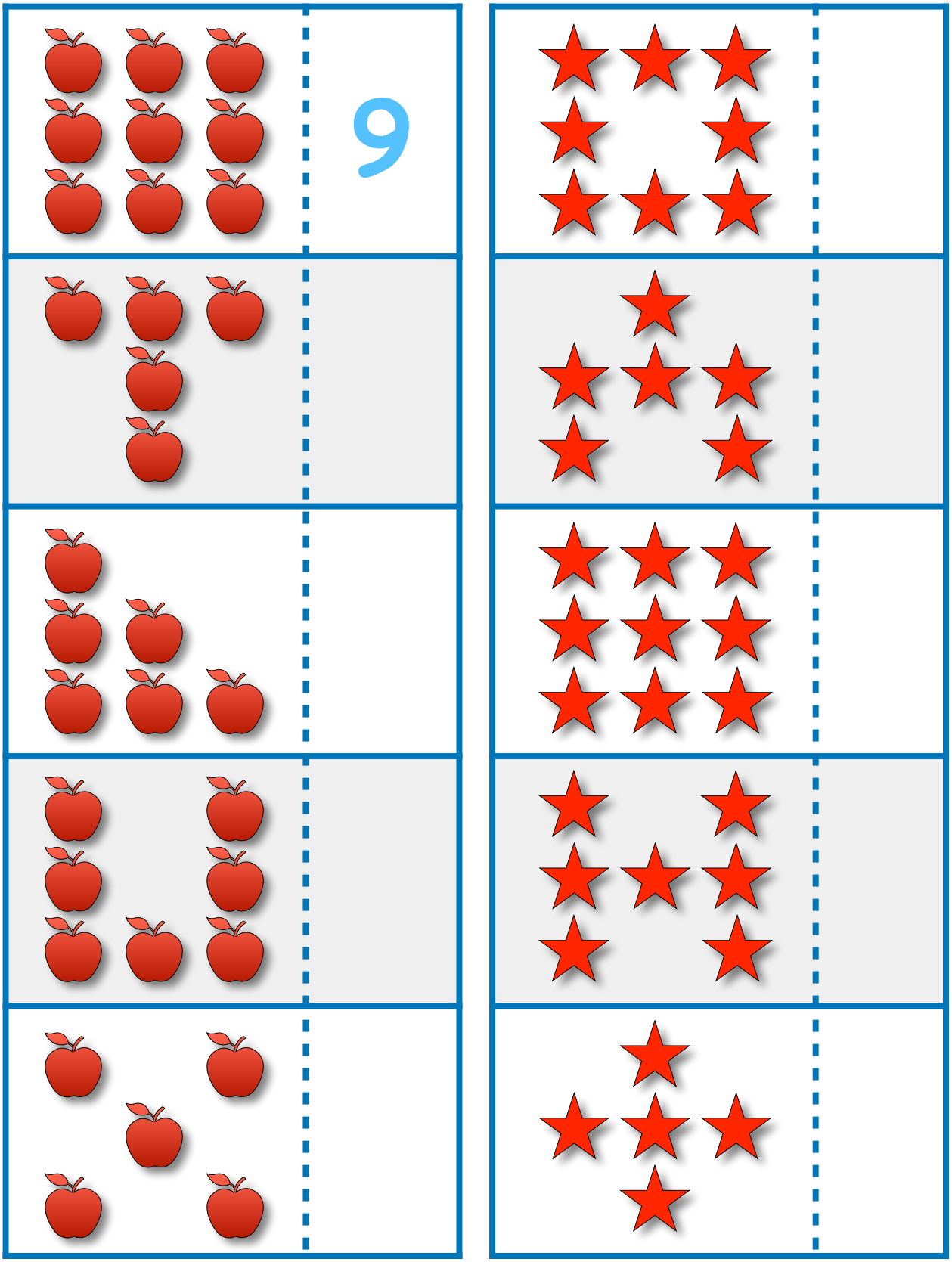

Count to 9: How many apples/stars are there in each group?

© playworksheet.com