Count Coins: Penny, Nickel, Dime, Quarter

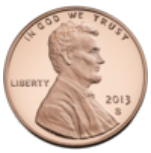	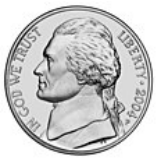	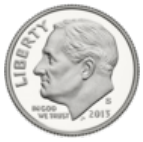	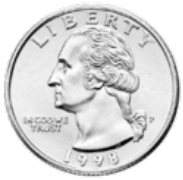
Penny 1¢	Nickel 5¢	Dime 10¢	Quarter 25¢

Count the coins and write the total amount in each group.

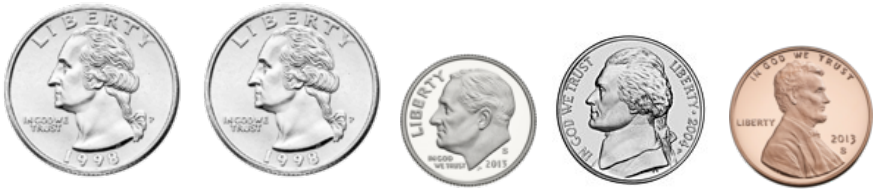	66¢
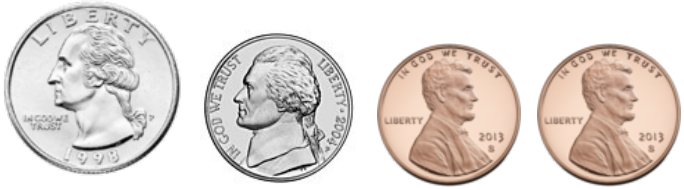	_____
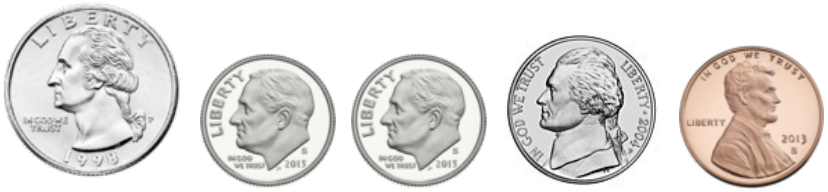	_____
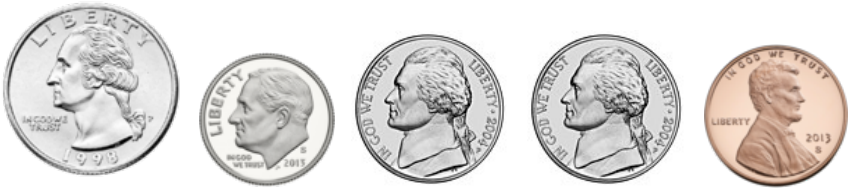	_____
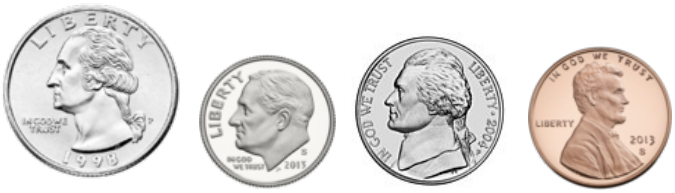	_____

© playworksheet.com