Place Value: Ones and Tens

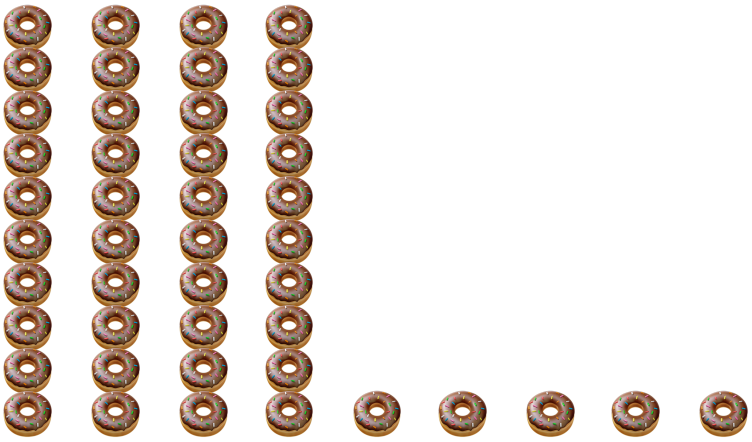

Count the groups of ten and the groups of one. Write the number for each, then add them up to get the total.

Tens: _____

Ones: _____

Total: _____

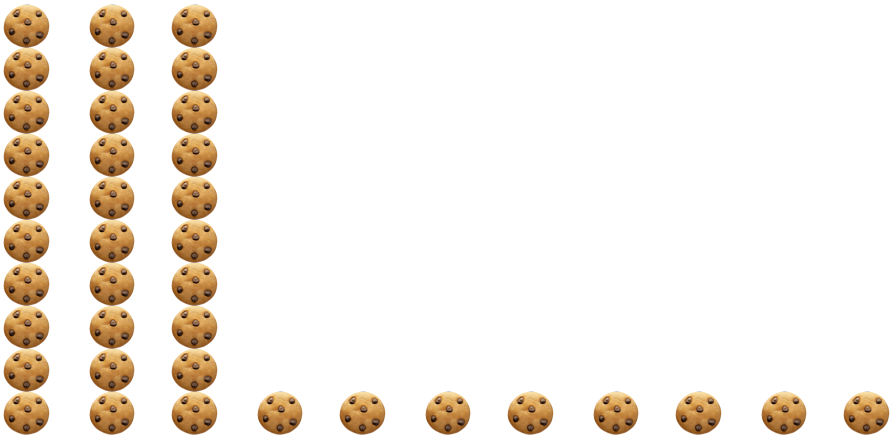

Tens: _____

Ones: _____

Total: _____

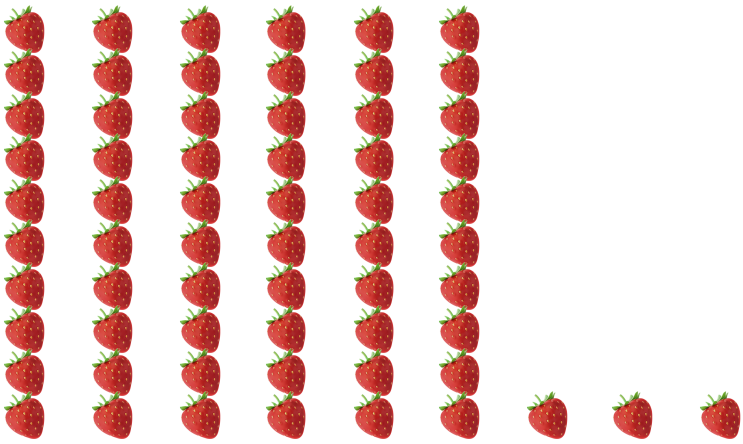

Tens: _____

Ones: _____

Total: _____

© playworksheet.com