# Faces, Edges and Corners of 3D Shapes

Write down how many faces, edges, and corners each shape has.

| shape | faces | edges | corners |
|---|---|---|---|
| 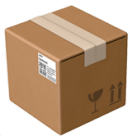 cube | 6 | 12 | 8 |
| 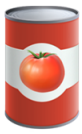 cylinder | | | |
| 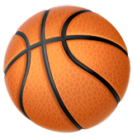 sphere | | | 0 |
| 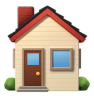 pentagonal prism | | | |
| 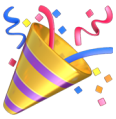 cone | 1 | | |

© playworksheet.com