Count and Subtract Numbers

Subtract the fishes, and then write how many are left under each line.

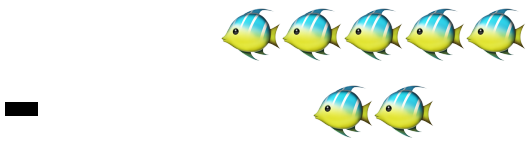	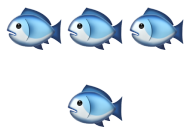
3	
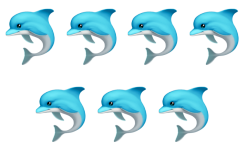	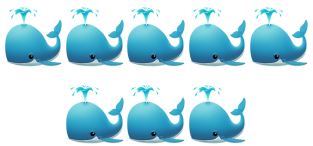
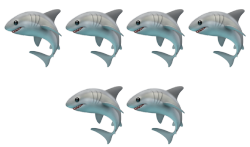	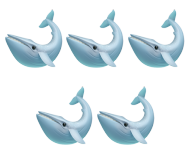

© playworksheet.com

Count and Subtract Numbers

Subtract the foods, and then write how many are left under each line.

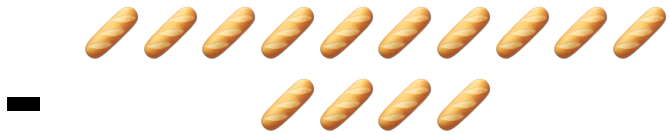	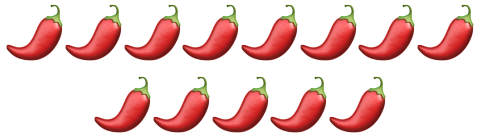
6 _____	_____
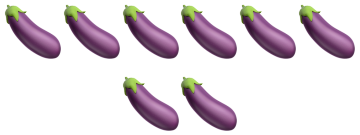	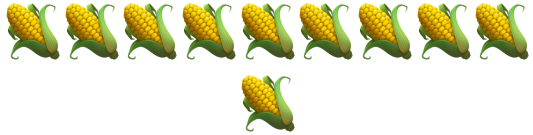
	_____
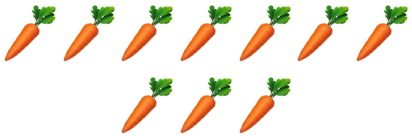	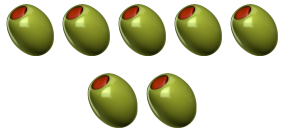
_____	_____

© playworksheet.com