Count by Tens

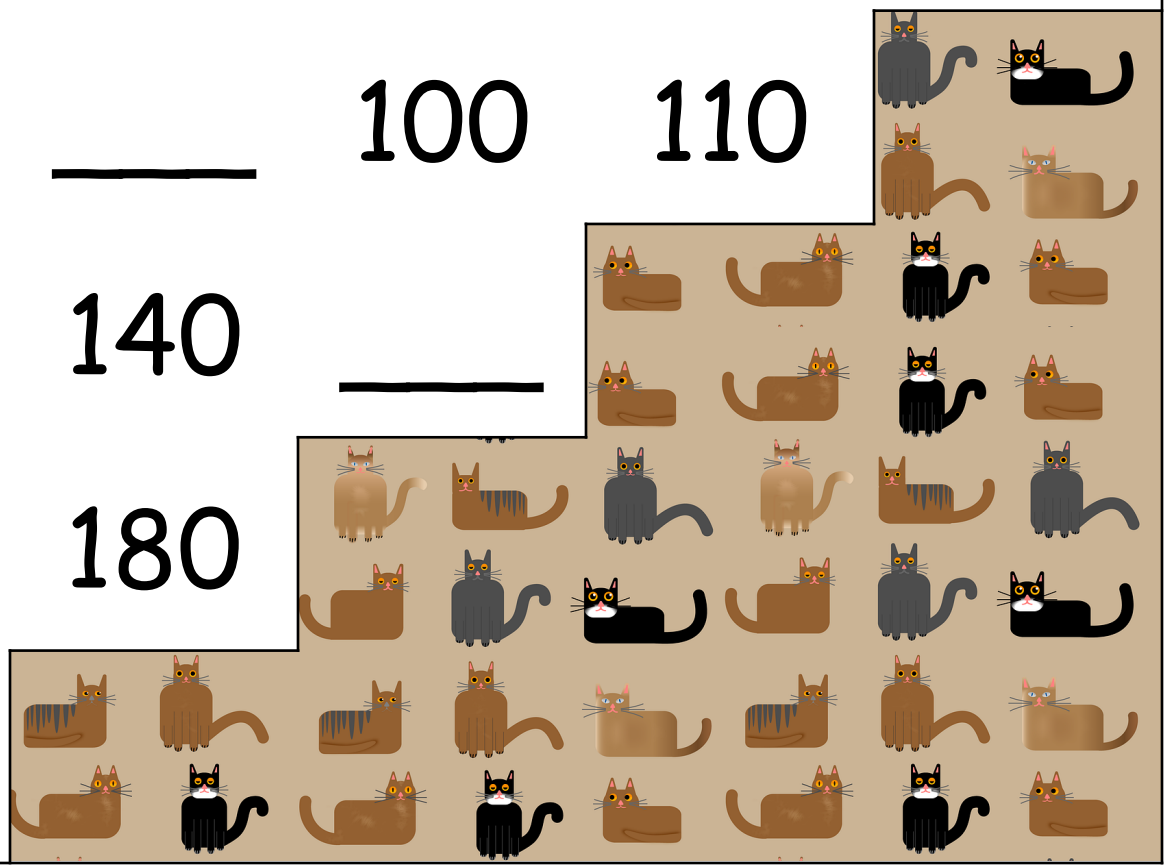

Count by tens and fill in the missing numbers.

10	20	30	____	50	____
70	____	____	100	110	
____	130	140	____		
160	____	180			
____	200				

© playworksheet.com