Pentagons, Hexagons, Octagons

Trace each shape with your finger. Count how many sides and corners they have.

pentagon

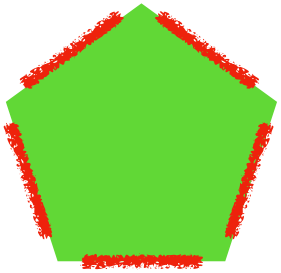

_____ sides

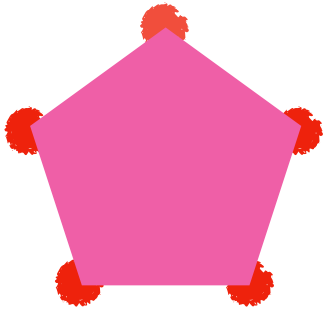

_____ corners

hexagon

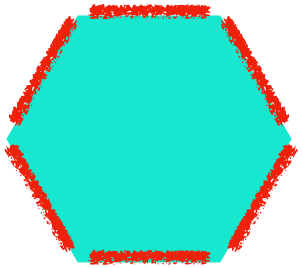

_____ sides

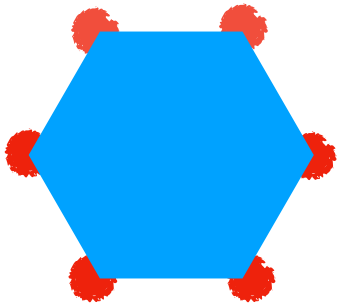

_____ corners

octagon

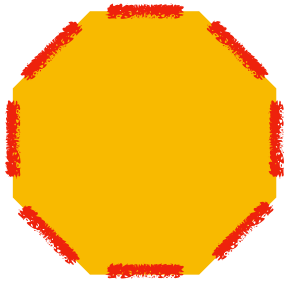

_____ sides

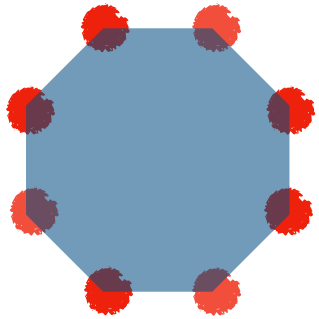

_____ corners

© playworksheet.com